contents and sample pages

Title	Starting Points
Author(s)	Paul Swan & Len Sparrow
ISBN/ISSN	978-1-875900-41-1
Published by	AAMT Inc.

This document is copyright and has been made available with permission.

Please contact the Australian Association of Mathematics Teachers to purchase this product.

AAMT is the nation's premier organisation of mathematics educators: supporting and enhancing the work of teachers; promoting the learning of mathematics; representing and promoting interests in mathematics education.

POST GPO Box 1729 Adelaide SA 5001
PHONE 08 8363 0288
FAX 08 8362 9288
EMAIL office@aamt.edu.au
INTERNET www.aamt.edu.au

Contents

SHAPE & SPACE 7

Pentominoes 9
Discovering Pentominoes 10
Perimeter/Area Relationships 11
Fence Building 12
Directions 13
Nets 14
Symmetry 15
Pent Up 16
Two Tile Tessellations 17
Tessellations with Gaps 18
Do All Quadrilaterals Tessellate? 19
Escher-Type Tessellations 20
Tangrams 21
Symmetrical Shapes 22
Tangram Jigsaws 23
Tangram Table 24
Design a Pattern 25
Symmetry 26

NUMBER 27

Fractions 29
More Fractions 30
Calculating With Your Eyes Closed 31
Calculator Clues 32
Patterns in Place Value 33
Comparing Calculations 34
Squaring Up 35
Jigsaws 36
Routes 37
The Calendar 38
Boxed In 39
Still Boxed In 40
Calendar Conundrums 41
Two Feet and One Hand 42
Total Ten 43
Symmetrical Standing 44
Sort Yourself Out 45
Draw a Large Hundred Square 46
Skittles 47
Pyramid 48
Sparrows and Crumbs 49
Cutting Up the Number Track 50
It's All in the Head 51
Connect Three 52
What Comes Next? 53
Tell Me About the Answer 54

CHANCE 55

The Language of Chance 57
Swap Cards 58
It's in the Bag (Sampling) 59
Happy Families 60
Heads and Tails 61

MISCELLANEOUS 63

Mathematics Trail 65
Would You Rather? 66
Gnome Homes 67
Pricing Gnome Homes 68
Gnome Gardens 69
Fencing Gnome Properties 70
Be a Brick Pavement Designer 71

REPRODUCIBLE PAGES 73

Pentomino Pieces 75
Tessellating Shapes 76
Tessellating Shapes 77
Tessellating Shapes 78
Tessellating Shapes 79
Tessellating Shapes 80
Hundred Charts / Escher Grids 81
Calculator Key Press Chart 82
Hundred Chart 83
Ninety-nine Chart 84
Seven Piece Tangram 85
Chance Words 86
Calendar Conundrums 87

ANSWERS to selected questions 89

Tessellations with Gaps

Many regular polygon tiles won't tessellate on their own, for example, octagons. They leave gaps. But what are these gaps like?

Preparation

Plenty of regular polygon tiles with the same edge length.

The Lesson

Show an example of a tessellation with gaps, for example octagons and squares.

Challenge pairs of children to explore octagons and find gaps other than squares.

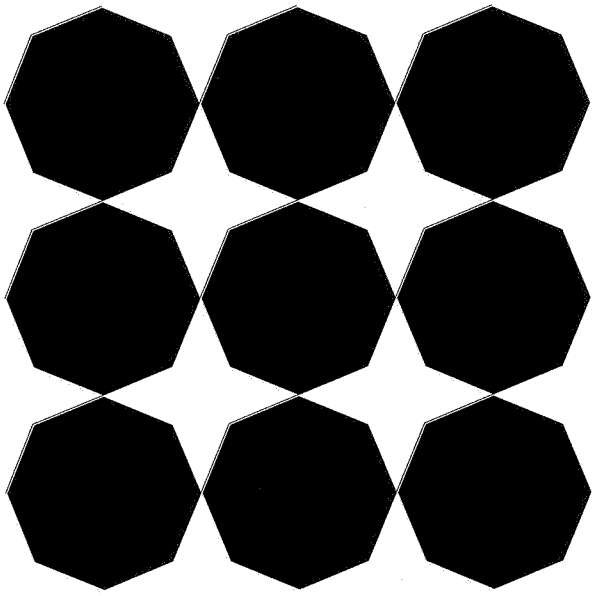

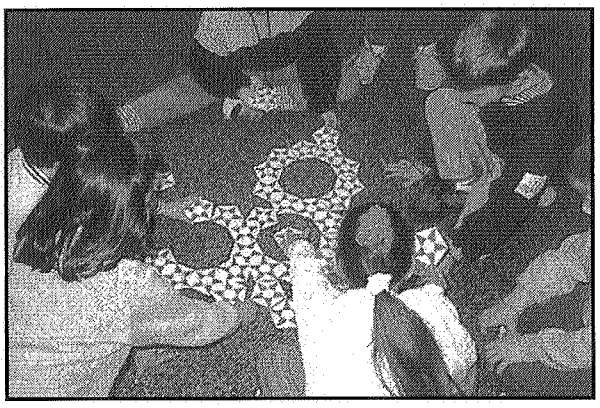

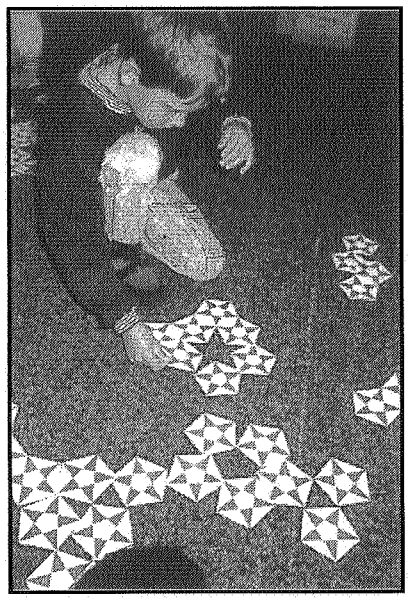

Other pairs of children could explore pentagons and gaps.

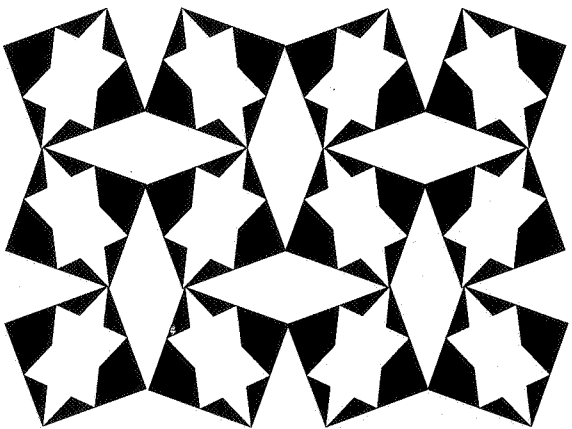

Some could be challenged to find examples of gaps with shapes that do tessellate by themselves, for example, squares.

Pricing Gnome Homes

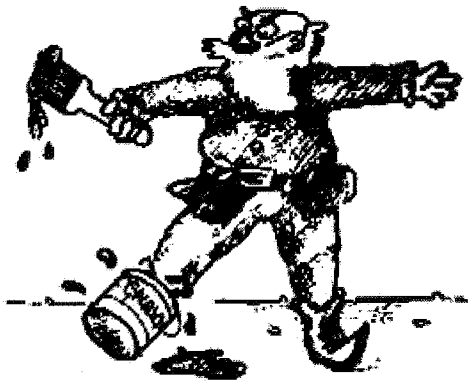

Gnineteen
Shrubbery Gardens
Orchard Lane
Gnorwich
United Kingdom

Dear Friend

I am delighted to hear that the gnome homes are nearly completed! Well done!

The Board of Old Gnomes desperately needs your help...

* Please investigate the costs of the 15 gnome homes.
  * Rates $100 for each square unit of ground covered.
  * Paint $10 for each exposed face (not the roof).

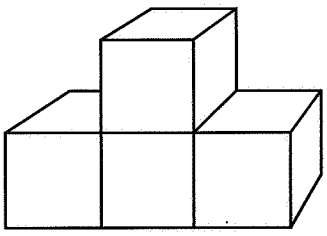

For example, design 4

Rates 3 x $100 = $300
Paint 12 x $10 = $120
Total $420

Please tell me:

* Which is the most expensive home? (deluxe model!)
* Which is the cheapest? (economy home!)
* Anything you notice about the prices?

Write back to the Chief Accountant Gnoris. Set out your work — diagrams and costs — neatly (his eyesight isn't very good!).

Your gnoble friend, Gnorman.